Oxford Cambridge and RSA

Tuesday 19 October 2021 – Morning

A Level Geography

H481/03 Geographical debates

Resource Booklet

Time allowed: 2 hours 30 minutes

INSTRUCTIONS
- Use the Resource Booklet to answer the questions in Section A.
- Do **not** send this Resource Booklet for marking. Keep it in the centre or recycle it.

INFORMATION
- This document has **4** pages.

© OCR 2021 [601/8576/4]
DC (RW/CT) 300158/3

OCR s an exempt Char ty

Fig. 1 The greenhouse effect

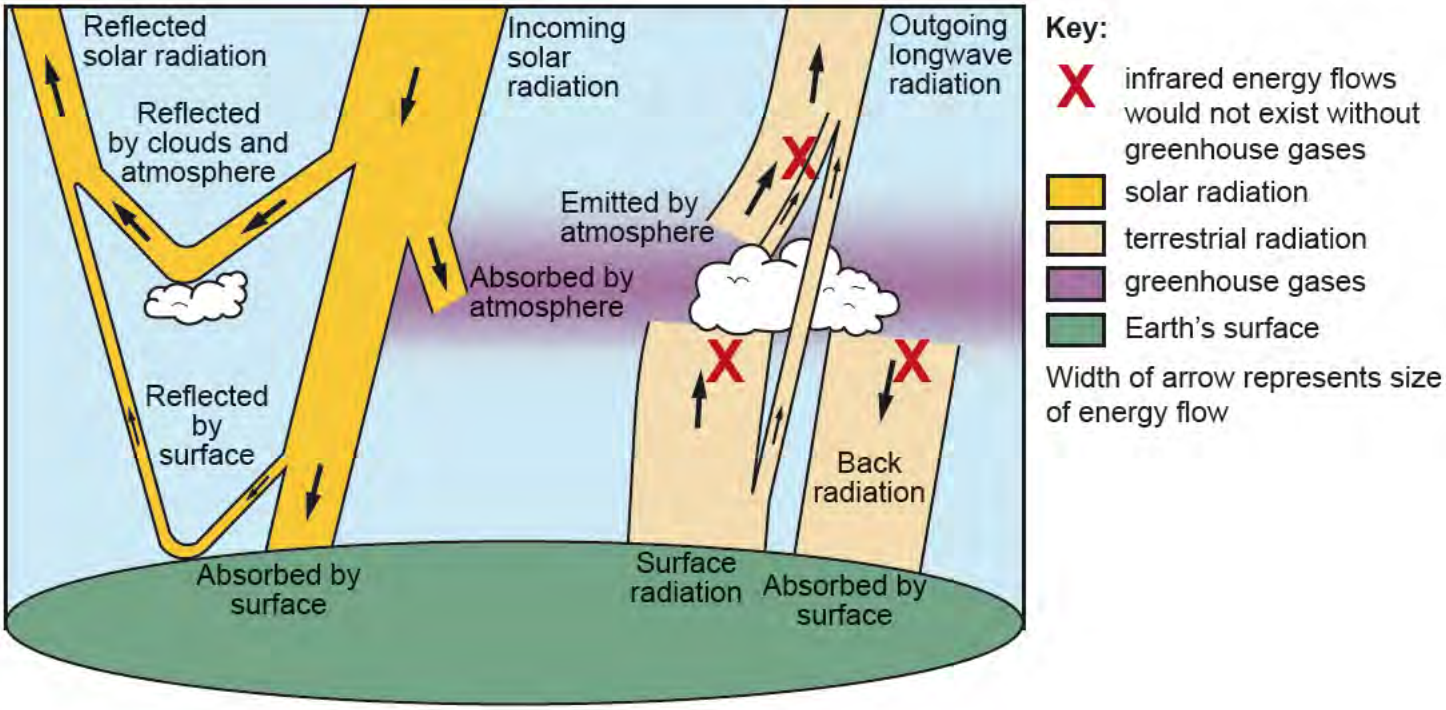

Fig. 2 Global distribution of people living with dementia in 2015

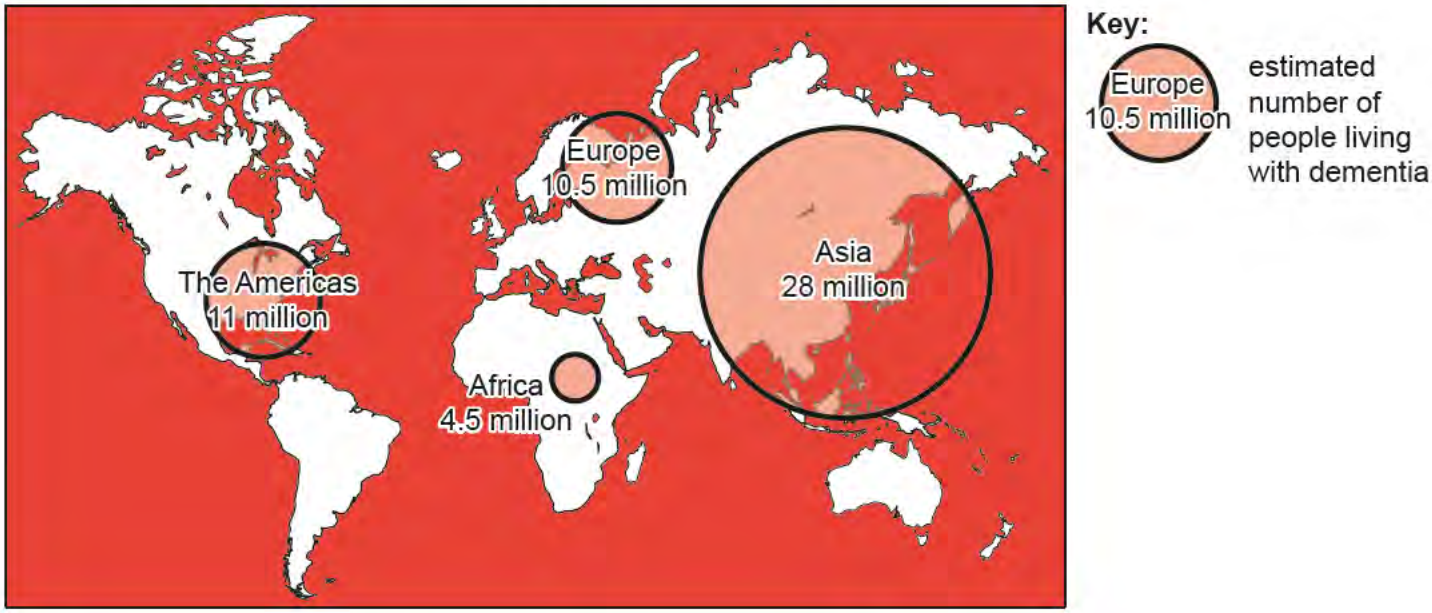

Fig. 3 The pattern of circulation in the North Atlantic

Item removed due to third party copyright restrictions. Link to material: https://www.weatheronline.co.uk/reports/wxfacts/North-Atlantic-Drift-Gulf-Stream.htm

Fig. 4 Global distribution of organic agriculture in 2015

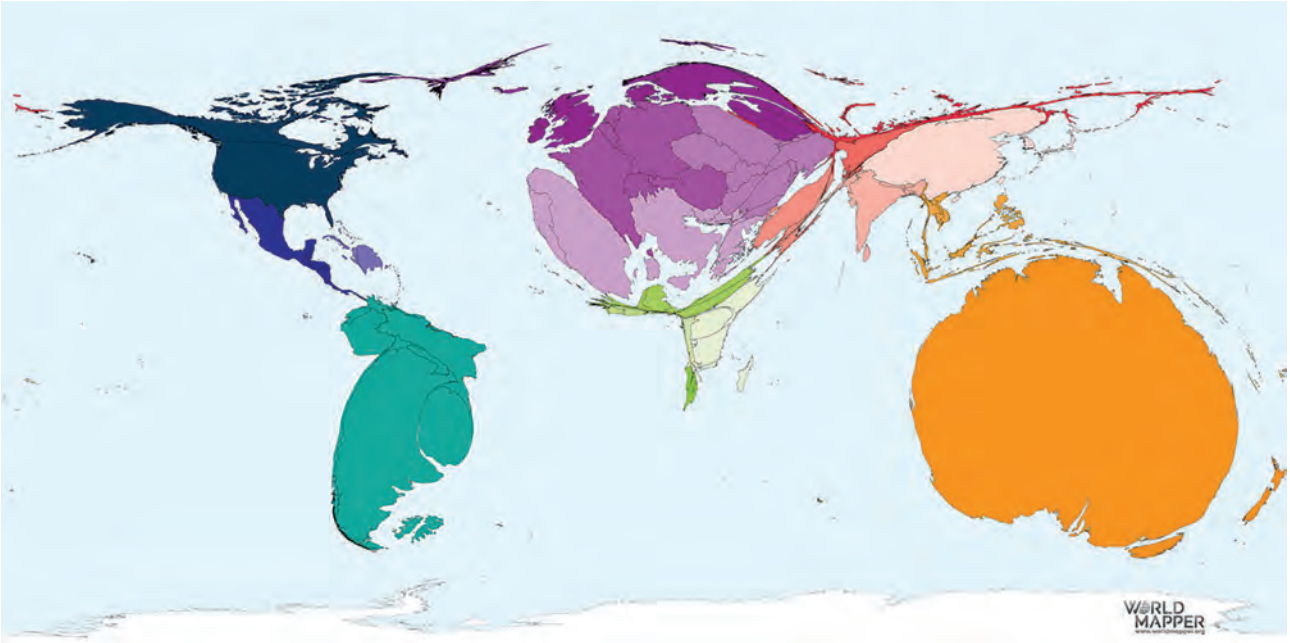

The size of the country represents the proportion of all organic agricultural hectares in the world that are farmed in that country.

Colours are used to distinguish between different countries.

Fig. 5 Part of a rift valley in Iceland

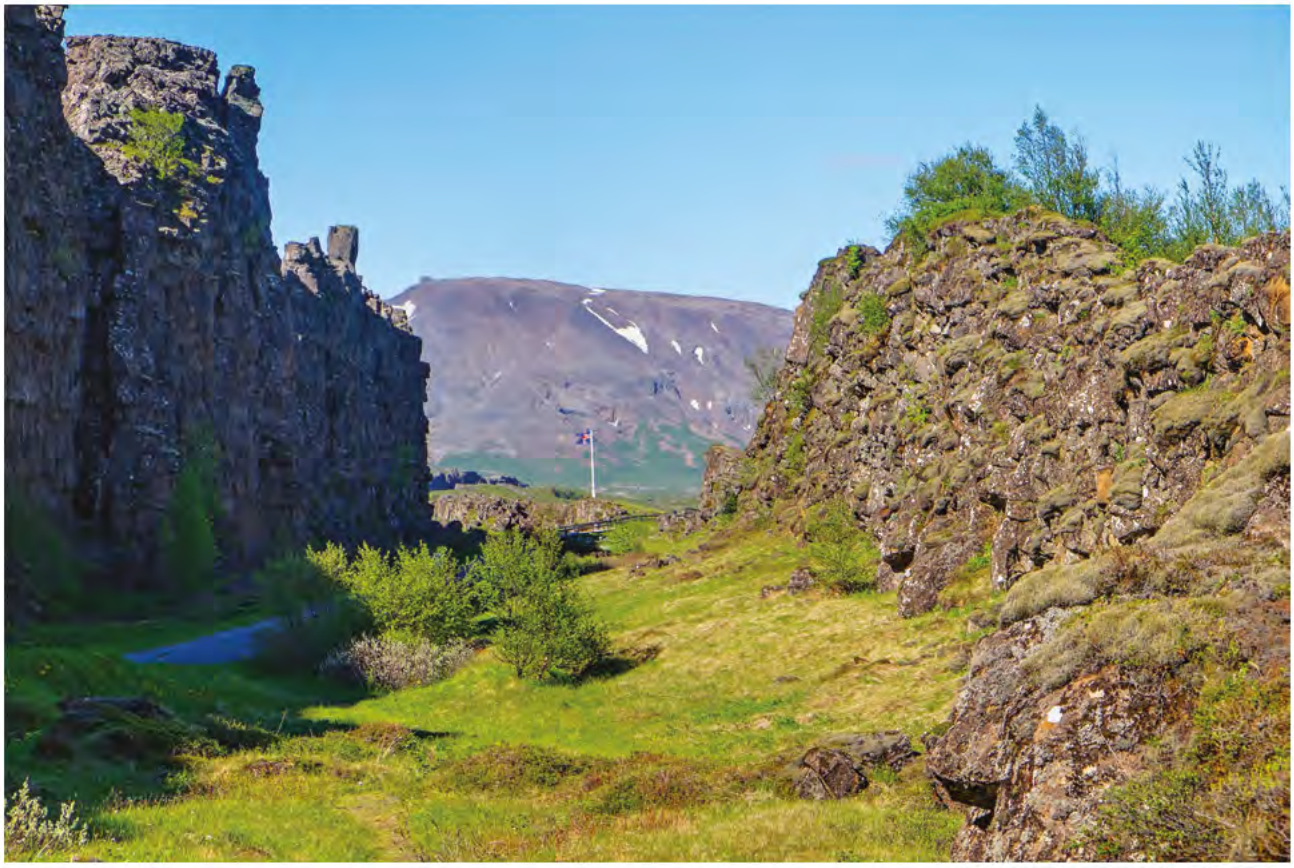

OCR
Oxford Cambridge and RSA

Copyright Information

OCR is committed to seeking permission to reproduce all third-party content that it uses in its assessment materials OCR has attempted to identi y and contact all copyright holders whose work is used in this paper o avoid the issue o disclosure o answer-related in ormation to candidates all copyright acknowledgements are reproduced in the OCR Copyright Acknowledgements Booklet his is produced or each series o examinations and is reely available to download rom our public website (www ocr org uk) a ter the live examination series

OCR has unwittingly ailed to correctly acknowledge or clear any third-party content in this assessment material OCR will be happy to correct its mistake at the earliest possible opportunity

For queries or urther in ormation please contact he OCR Copyright eam he riangle Building Sha tesbury Road Cambridge CB2 8EA

OCR is part o the Cambridge Assessment Group Cambridge Assessment is the brand name o University o Cambridge Local Examinations Syndicate (UCLES) which is itsel a department o the University o Cambridge

© OCR 2021